Name _____

Adding 2

Homework ✓

△ △ △ △ △ △

4 + 2 = 6

△ △ △

3 + 2 = _____

△

1 + 2 = _____

△ △ △
△ △ △

6 + 2 = _____

Directions: Draw the part being added. Write how many in all.

Count up to 50 Maze

Start	1	2	8	2	3	7
5	4	3	4	11	12	13
6	7	8	9	10	140	14
21	20	19	18	17	16	15
22	23	24	33	34	12	73
27	26	25	32	35	36	37
28	29	30	31	29	94	38
45	44	43	42	41	40	39
41	46	47	48	49	50	Finish

Name _____

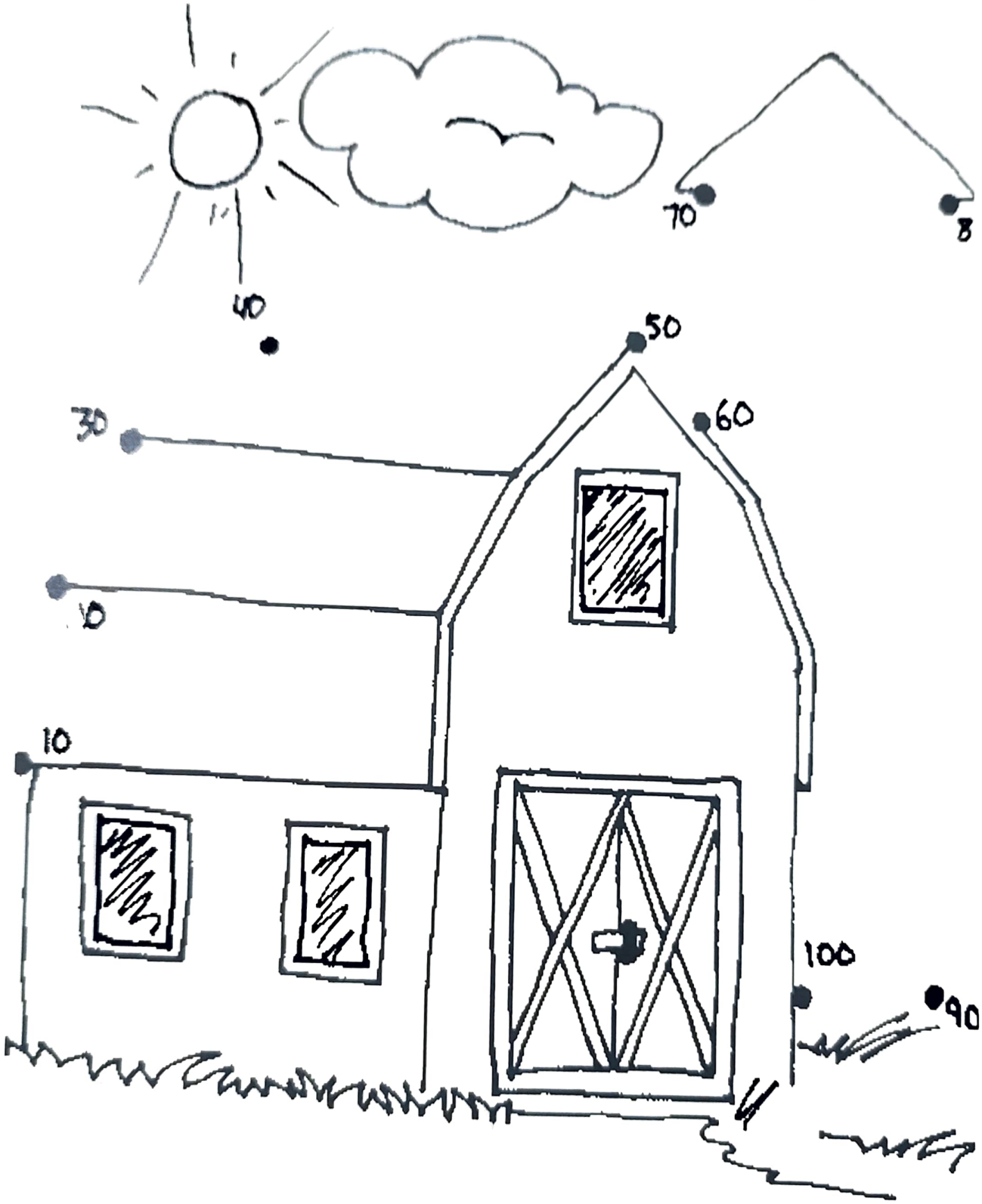

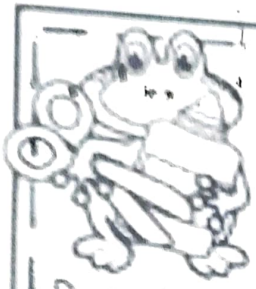

Name _____

Froggy School

Count by 10s

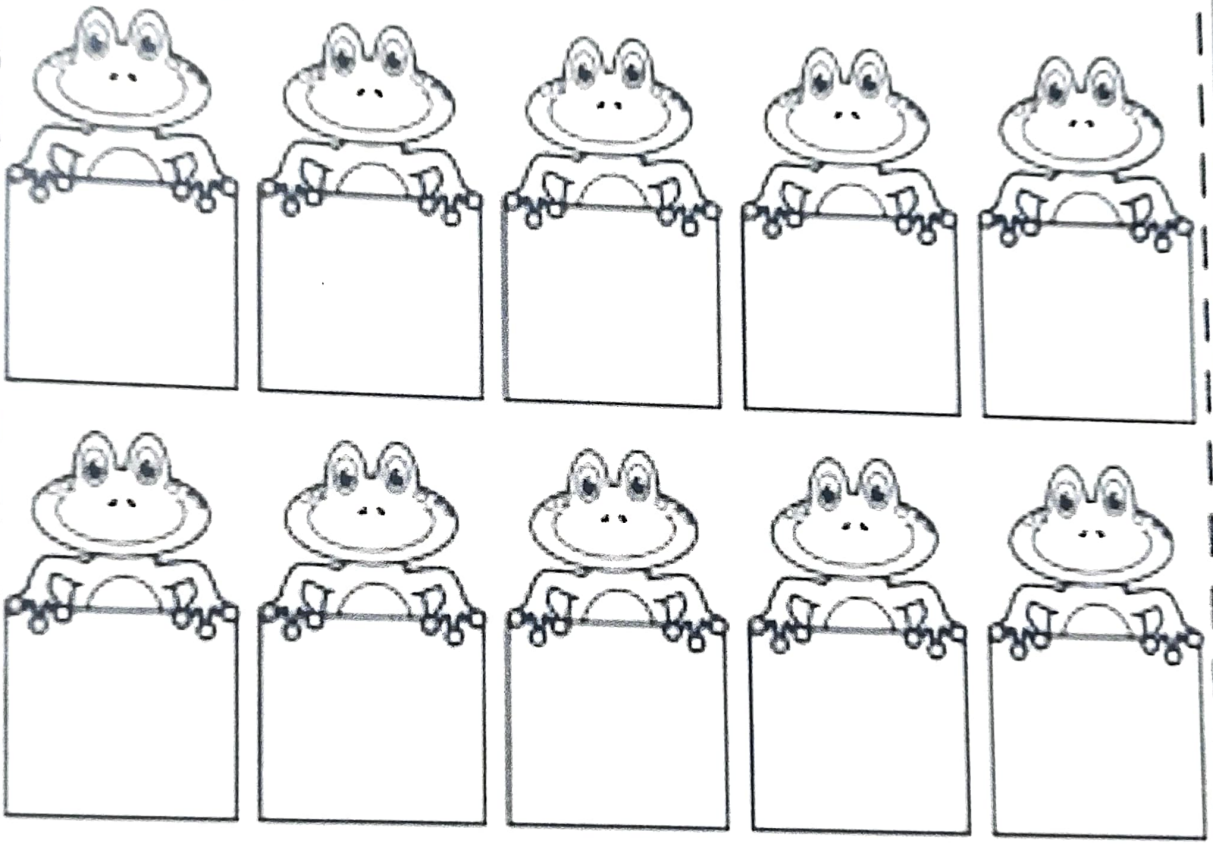

Directions: Cut and paste then numbers in the correct order. Color the pictures.

10	50	70	20	80
60	90	30	100	40