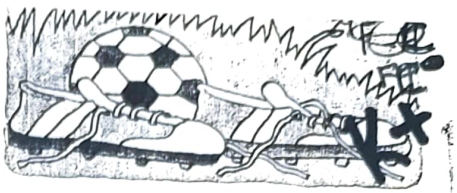

Add.

H 3 + 5 = ____

I 5 + 5 = ____

J 6 + 2 = ____

K 0 + 6 = ____

L 4 + 4 = ____

M 8 + 1 = ____

N 7 + 0 = ____

O 5 + 2 = ____

P 4 + 6 = ____

Q 6 + 3 = ____

R 1 + 7 = ____

S 9 + 0 = ____

T 1 + 0 = ____

U 2 + 5 = ____

V 1 + 9 = ____

5 + 0 = ____

4 + 3 = ____

3 + 6 = ____

9 + 1 = ____

8 + 2 = ____

1 + 5 = ____

2 + 6 = ____

7 + 1 = ____

4 + 5 = ____

7 + 2 = ____

2 + 8 = ____

3 + 7 = ____

0 + 8 = ____

5 + 1 = ____

1 + 4 = ____

5 + 4 = ____

7 + 3 = ____

6 + 1 = ____

5 + 3 = ____

2 + 4 = ____

1 + 2 = ____

1 + 8 = ____

8 + 0 = ____

6 + 4 = ____

1 + 6 = ____

2 + 7 = ____

3 + 2 = ____

W Dale made 6 goals. Kris made 2 more goals than Dale. How many goals did Kris make? ____

Challenge

Write 5 pairs of addends whose sum is 9. ____

____ ____

____ ____

Charles E. Merrill Publishing Co., Copyright © 1987, 1985 by Bell & Howell

Name _____ K+

6	10	4	9	7	6
-2	-5	-1	-8	-5	-1
___	___	___	___	___	___

4 + 2 + 1 + 0 =	6 + 0 + 2 + 0 =
2 + 3 + 4 + 1 =	3 + 5 + 1 + 1 =

10 - 5 = ____ + 2 = ____ + 2 = ____

9 + 2 = ____ - 1 = ____ - 6 = ____

3 + 5 = ____ + 2 = ____ - 9 = ____

4 + 5 = ____ - 6 = ____ + 2 = ____

6 + ____ = 10	10 - ____ = 3
5 + ____ = 8	9 - ____ = 6

FH

Name _____

My Dog

I love my dog. My dog loves me. He likes me to rub his belly. He likes me to feed him cheese. He loves to sleep in my bed. He likes to be brushed. I'm so lucky to have him for a pet.

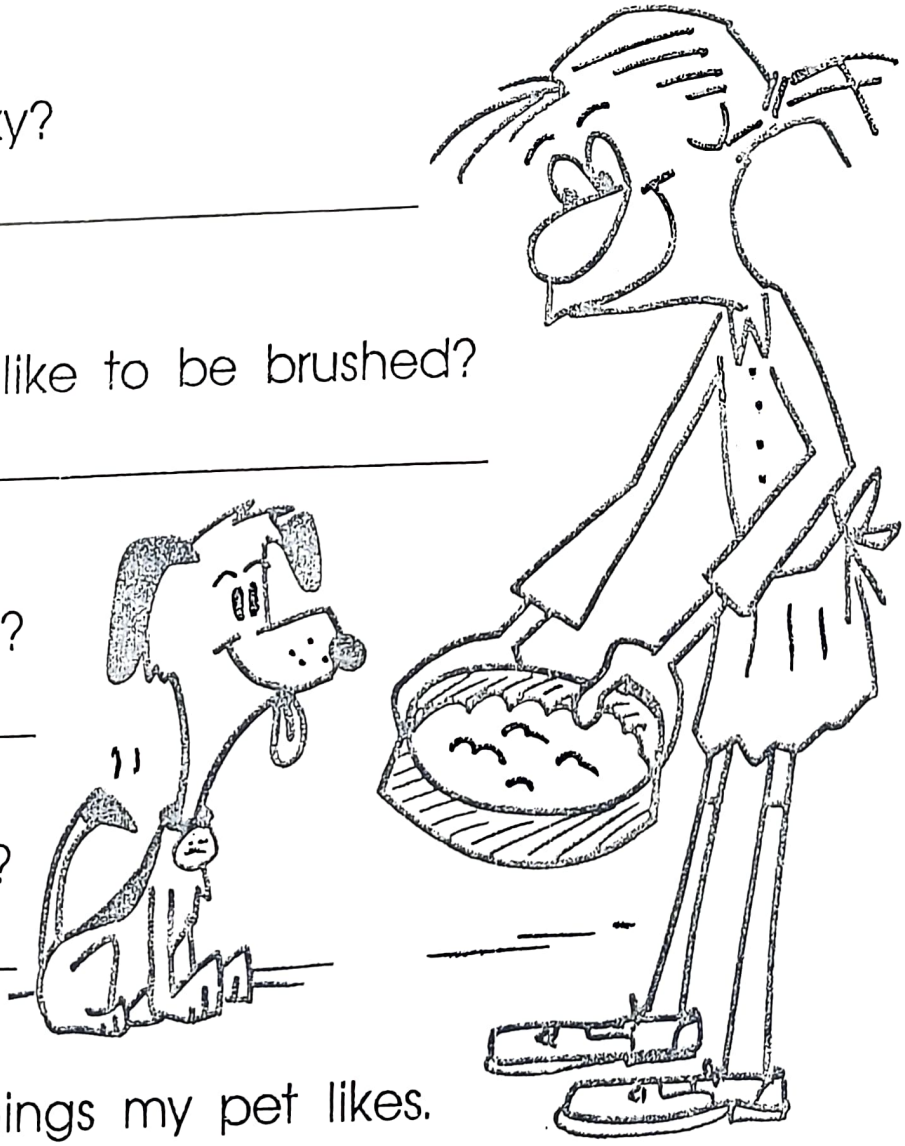

1. Why am I lucky?

_____

2. Does my dog like to be brushed?

_____

3. Who is my pet?

_____

4. Who loves me?

_____

5. Name three things my pet likes.

_____

6. Make a picture about the fifth sentence.

Adding Ones and Tens (II)

Name _____ Date _____

Add. Then find the balloon with the same sum and color it.

1.

34 + 15 = ____	21 + 23 = ____	51 + 15 = ____	5 + 81 = ____

2.

60 + 29 = ____	43 + 15 = ____	7 + 70 = ____	21 + 44 = ____

3.

27 + 12 = ____	32 + 23 = ____	42 + 50 = ____	21 + 72 = ____

4.

53 + 26 = ____	62 + 16 = ____	43 + 44 = ____	91 + 7 = ____

49 44 92 86 79 93 89 58 65 78 39 55 66 98 87 77

© Learning Horizons

Directions: Fill in the bubble beside the name of each picture.

1
- ○ fun
- ○ fan
- ○ fin

2
- ○ hum
- ○ him
- ○ ham

3
- ○ bed
- ○ bud
- ○ bid

4
- ○ rag
- ○ rug
- ○ rig

5
- ○ but
- ○ bit
- ○ bat

6
- ○ dog
- ○ dig
- ○ dug

7
- ○ tint
- ○ ten
- ○ tent

8
- ○ pig
- ○ peg
- ○ pug

9
- ○ pin
- ○ pan
- ○ pen

10
- ○ sunk
- ○ sink
- ○ sank

11
- ○ bag
- ○ big
- ○ bug

12
- ○ lick
- ○ luck
- ○ lock

Number Correct _____

Possible Score _____

©MCP All rights reserved.